Draw by hand **NEAT AND READABLE**

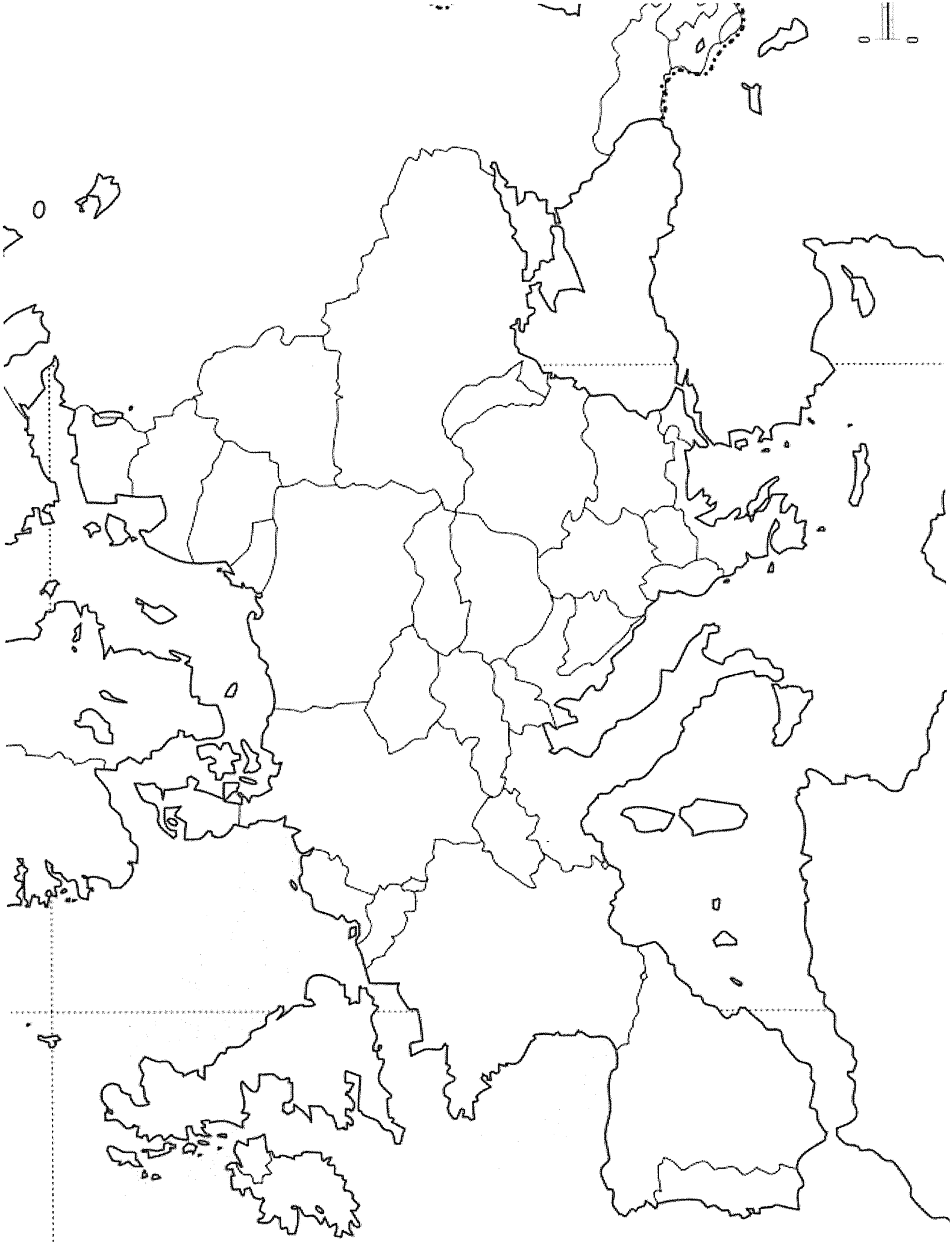

Locate and Label:

___All Major Countries

___All Major Capitals

___Oceans & Seas (Arctic O., Norwegian Sea, North Sea, Baltic Sea, Atlantic Ocean, Adriatic Sea, Mediterranean Sea, Black Sea)

___Major Rivers or Lakes (Rhine, Elbe, Dnieper, Danube, Volga)

___Major Geographical Features (Pyrenees, Alps Carpathian, Urals, Caucasus, Central Russian Upland)

___Key/Legend

___Compass (N,S,E,W)

___ Peninsulas (Scandinavian, Iberian, Balkan)

Use pages 108-121 of the Atlas

Name:_____ Date:_____ Period:_____

Use the Atlas to answer the following questions.

What is the area of Europe (square miles)? _____

What is the Estimated Population? _____

Use the Climate map on p. 109 to describe the different climates of Europe.

_____
_____
_____
_____
_____

Use the population density map on p. 109 to describe the spread of people throughout Europe.

_____
_____
_____
_____
_____

Use the map on p. 110 to summarize the environment and land use in Europe.

_____
_____
_____
_____
_____
_____

Using your prior knowledge and knowledge you've gained mapping to answer the following. If you could travel or live anywhere in Europe where would you choose to live and why?

_____
_____
_____
_____
_____
_____
_____
_____
_____

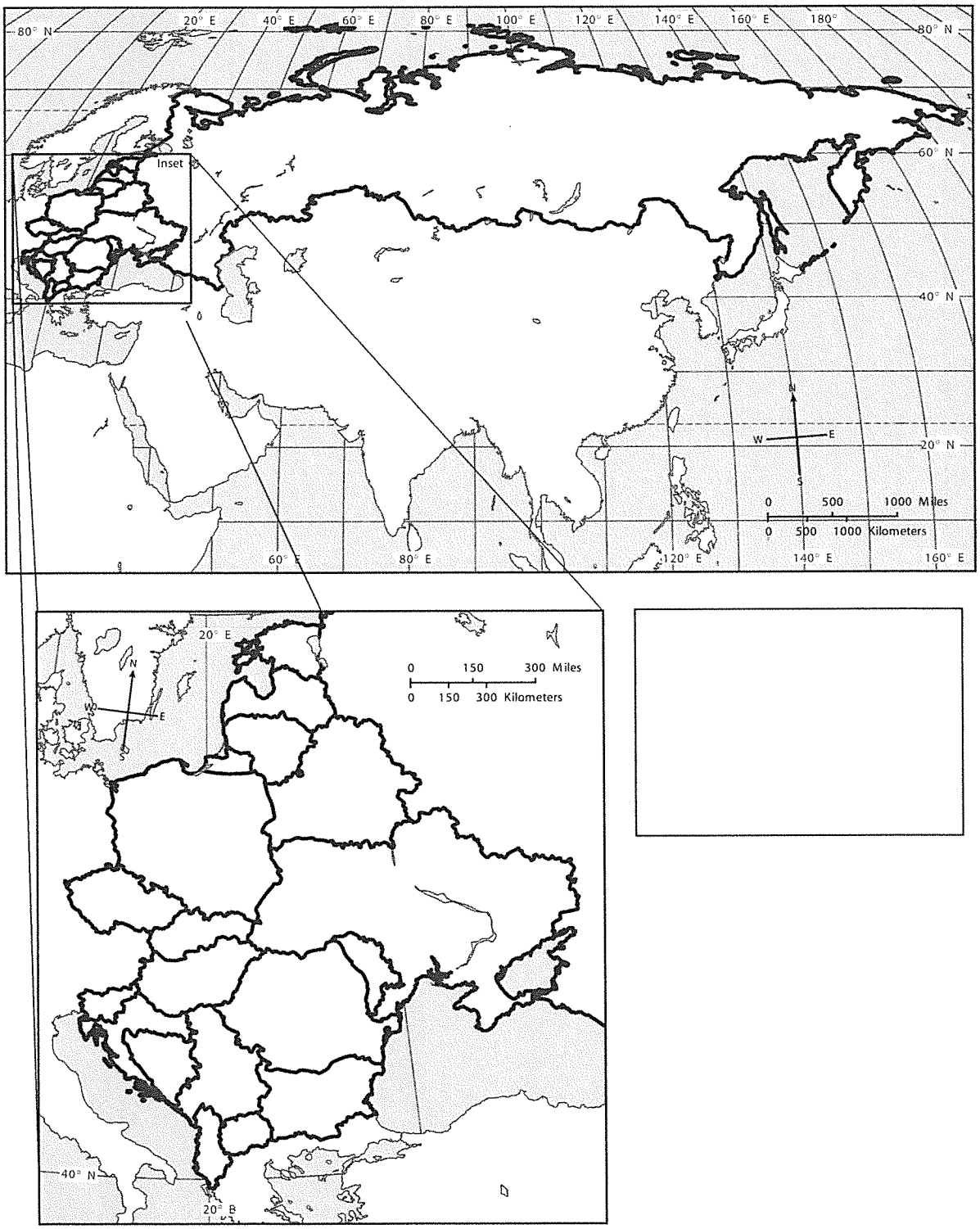


Maps.com
Prentice Hall-World Geography (Teacher's Resource-Mental Mapping)
Central Europe and Northern Eurasia: Political
p68_WGEO_tr_MM
2/1/02-2nd proof

# Western Europe: Political

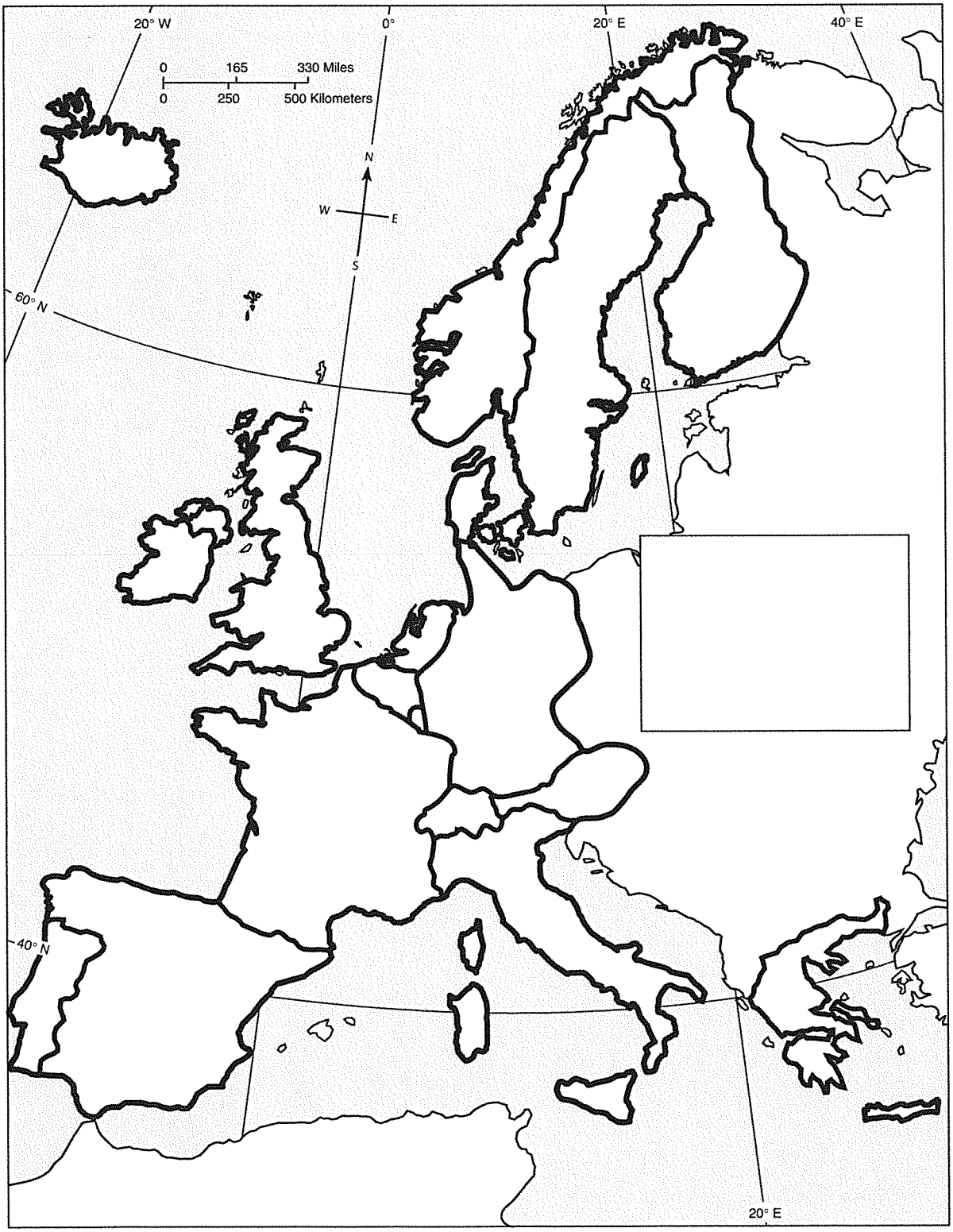